Divide by 1 and itself

1

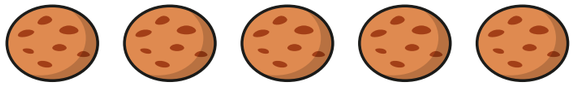

Annie has 5 cookies and some plates.

She wants to put 1 cookie on each plate.

a) How many plates will she need? ☐

b) Complete the calculation.

☐ ÷ ☐ = ☐

2

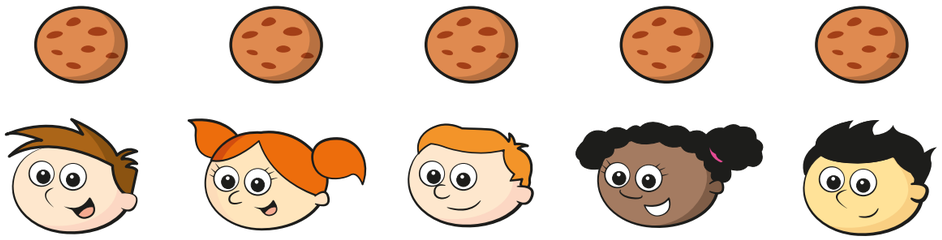

Annie has 5 more cookies.

She has 5 friends.

She shares the cookies equally between her 5 friends.

a) How many cookies does each child get? ☐

b) Complete the calculation.

☐ ÷ ☐ = ☐

3 **a)** Complete the calculations.

8 × 1 = ☐	13 × 1 = ☐	20 × 1 = ☐
8 ÷ 1 = ☐	13 ÷ 1 = ☐	20 ÷ 1 = ☐

b) What do you notice about multiplying and dividing by 1?

_____

_____

c) Use what you have noticed to complete these calculations.

7 × 1 = 7 ÷ ☐

10 ÷ 1 = 10 × ☐

☐ × 1 = 18 ÷ 1

4 Tick all the cards that have an answer of 1

7 ÷ 1	10 ÷ 10	5 ÷ 1
9 ÷ 9	18 ÷ 18	10 ÷ 2
6 ÷ 1	1 × 1	17 ÷ 1

How do you know if a division has an answer of 1?

© White Rose Maths 2019

5 Write >, < or = to compare the calculations.

a) 4 × 0 ◯ 5 ÷ 1

b) 24 × 1 ◯ 24 ÷ 1

c) 1 × 9 ◯ 9 ÷ 1

d) 13 ÷ 1 ◯ 31 × 0

e) 8 ÷ 8 ◯ 9 ÷ 9

f) 10 ÷ 1 ◯ 10 ÷ 10

6 Work out these calculations.

a) 8 ÷ 4 ÷ 1 = ☐

b) 25 ÷ 1 ÷ 5 = ☐

c) 9 × 4 ÷ 1 = ☐

d) 12 ÷ 1 × 4 = ☐

7

♥ ÷ ♥ = ▲

Complete this calculation.

■ × ▲ =

How did you work this out?

8

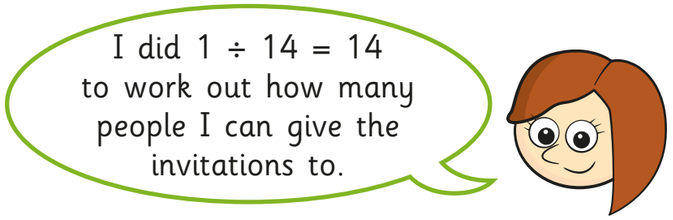

Rosie has 14 birthday invitations.

She wants to give them out to children in her class.

Each child will get 1 invitation each.

What mistake has Rosie made?

9

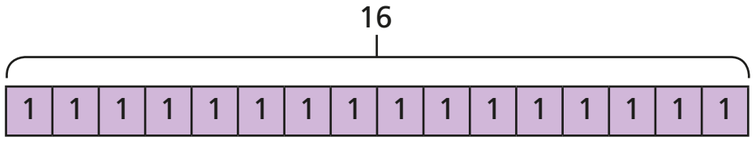

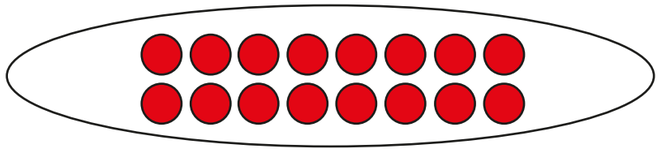

Explain how each image shows 16 ÷ 1

© White Rose Maths 2019